Moltiplicazioni

Osserva le moltiplicazioni e completa

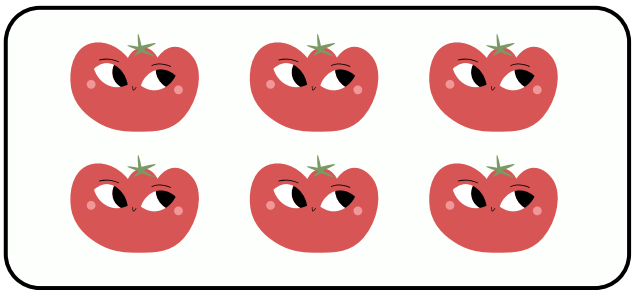

2 x ☐ = 6

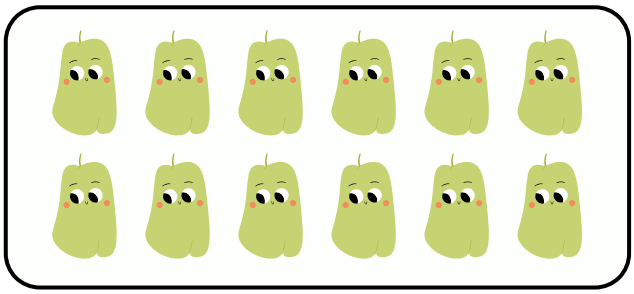

2 x ☐ = 12

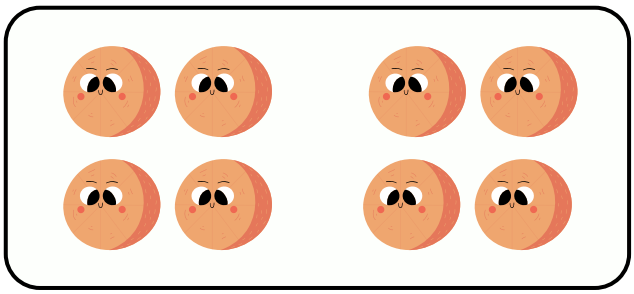

2 x ☐ = 8

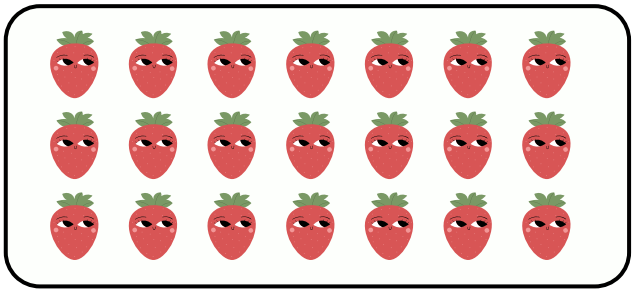

3 x ☐ = 21

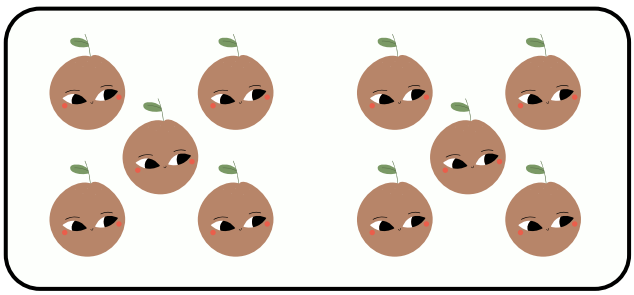

2 x ☐ = 10

Moltiplicazioni

Osserva le moltiplicazioni e completa

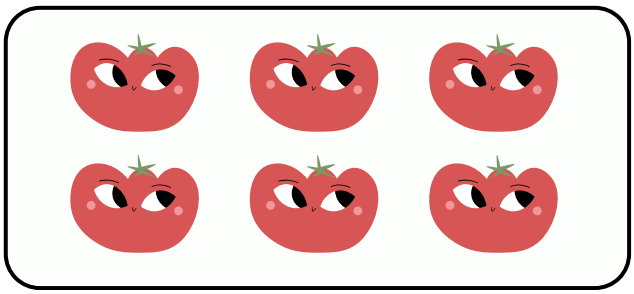

☐ x ☐ = ☐

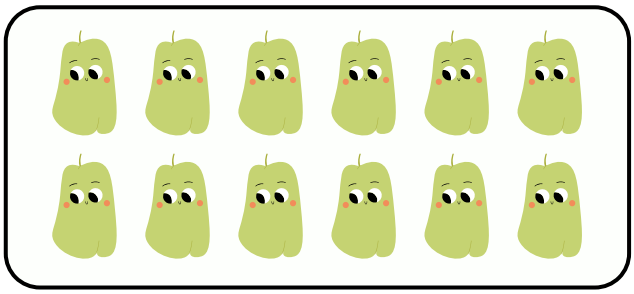

☐ x ☐ = ☐

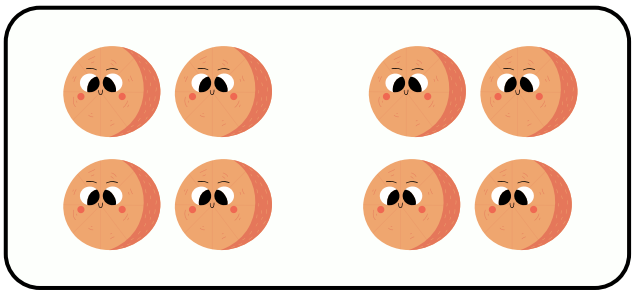

☐ x ☐ = ☐

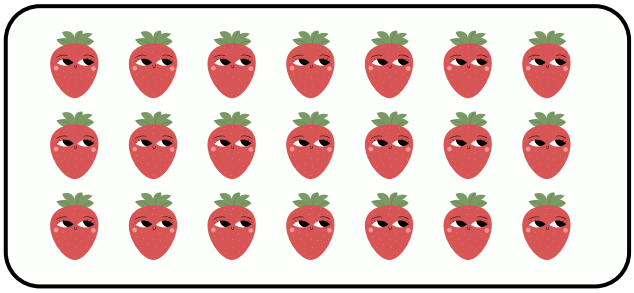

☐ x ☐ = ☐

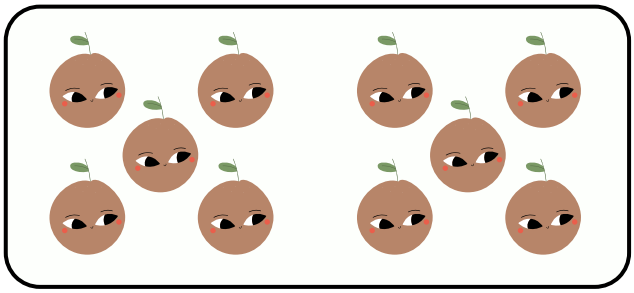

☐ x ☐ = ☐

Moltiplicazioni

Osserva le moltiplicazioni e completa

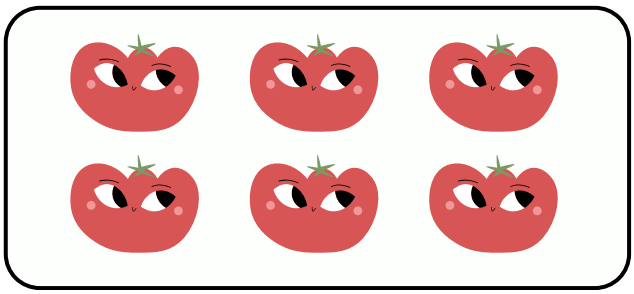

☐ x ☐ = ☐

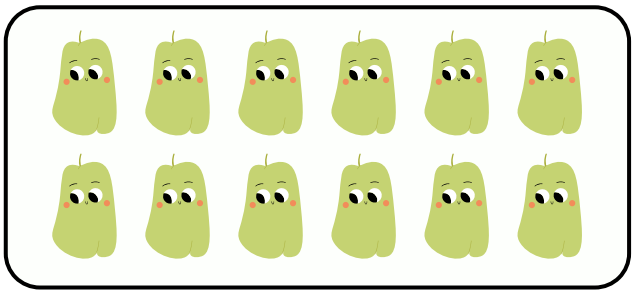

☐ x ☐ = ☐

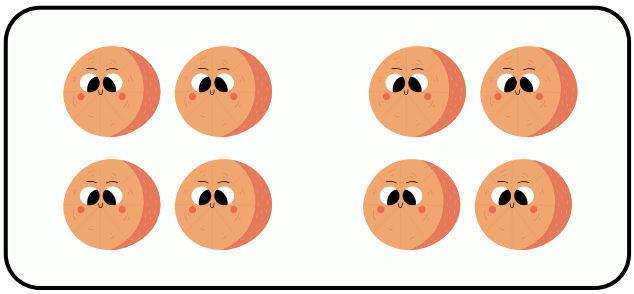

☐ x ☐ = ☐

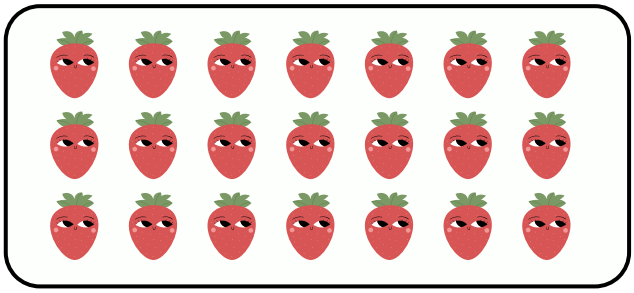

☐ x ☐ = ☐

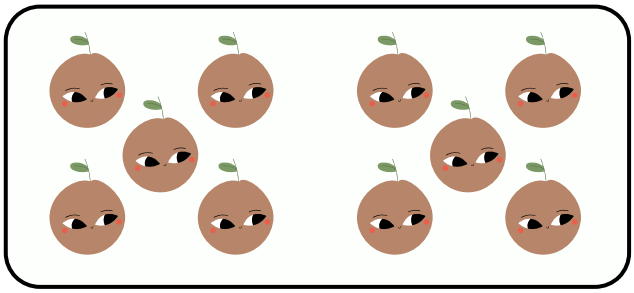

☐ x ☐ = ☐

Moltiplicazioni

Osserva le moltiplicazioni e completa

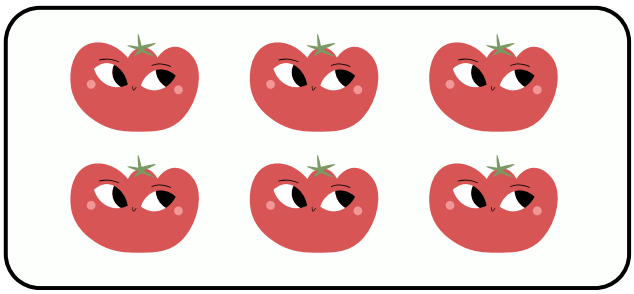

2 x ☐ = 6

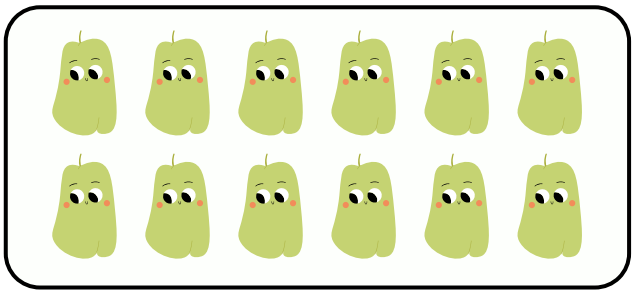

2 x ☐ = 12

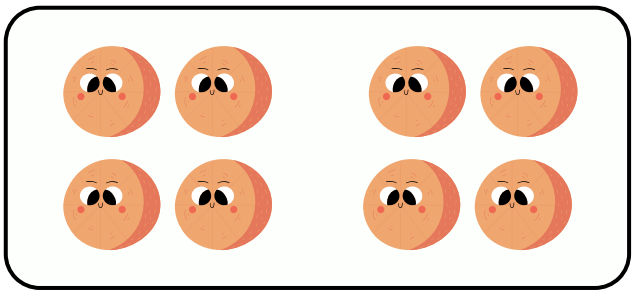

2 x ☐ = 8

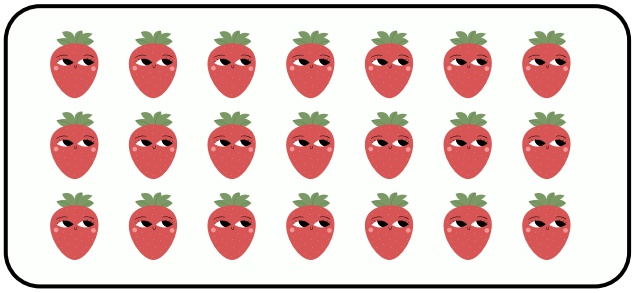

3 x ☐ = 21

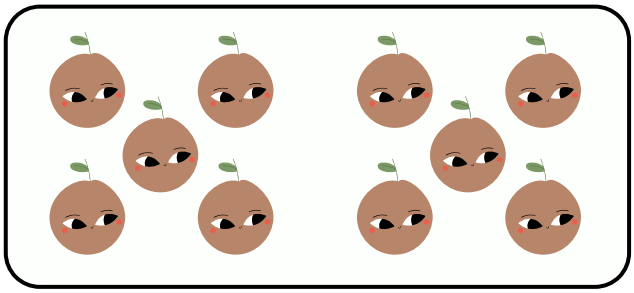

2 x ☐ = 10